Angles

1.- Amb el transportador d'angles mesureu els angles següents:

1

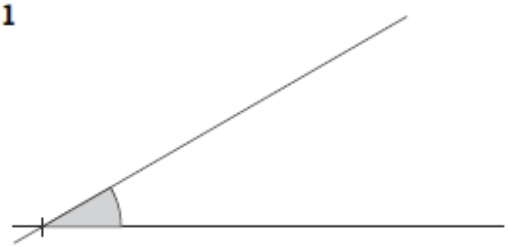

2

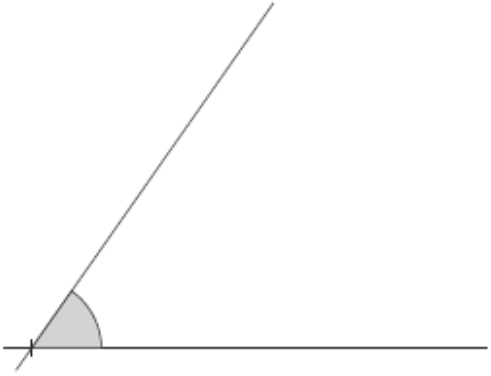

3

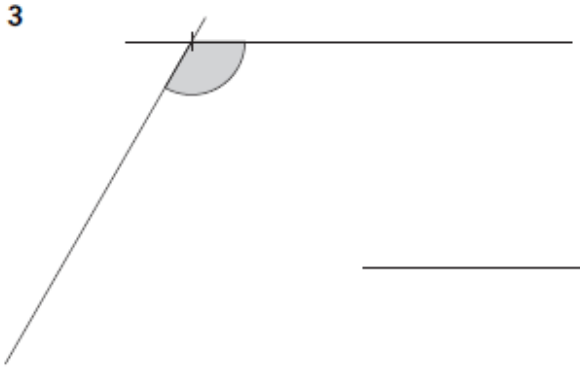

4

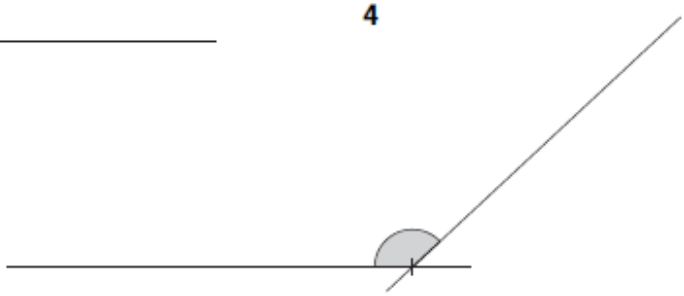

2.- Dibuixeu els següents angles:

a) 75° b) 145° 23°

3.- Mesureu els angles dels següents triangles:

6

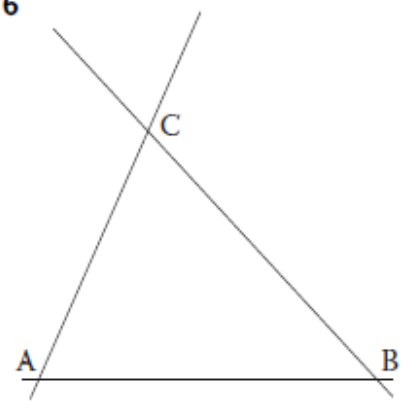

7

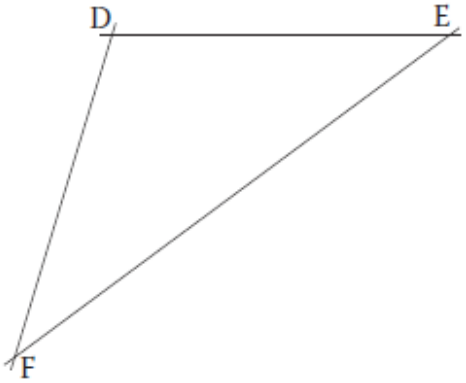

8

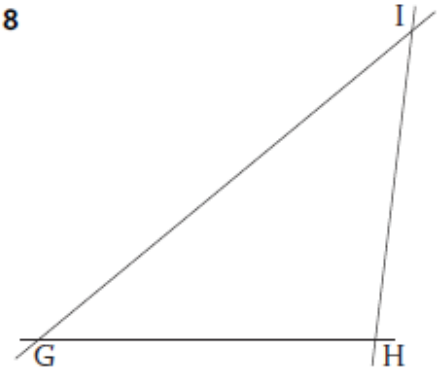

9

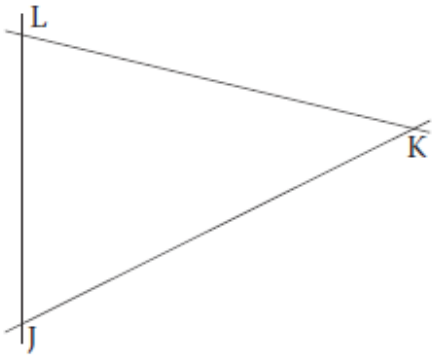

4.- Calculeu els angles desconeguts:

1 a

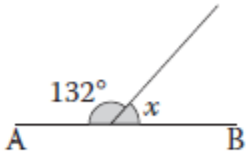

b

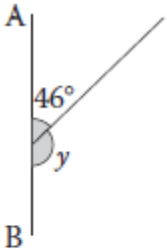

c

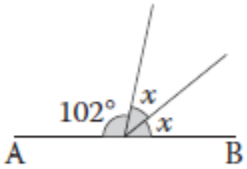

d

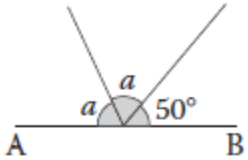

e

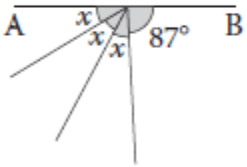

f

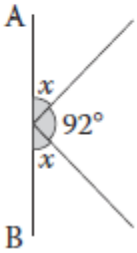

g

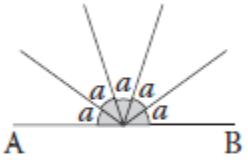

h

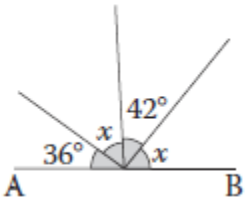

5.- Calculeu els angles desconeguts:

a

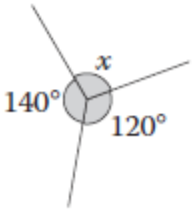

b

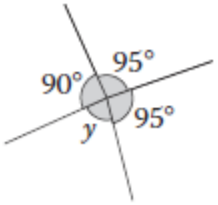

c

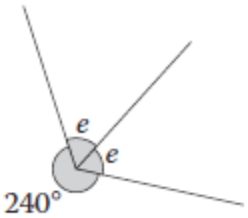

d

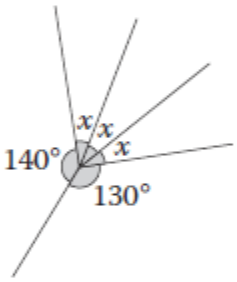

e

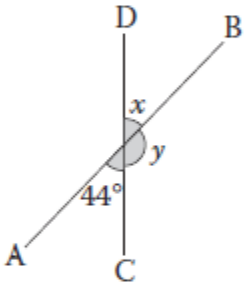

f

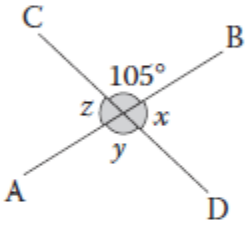

g

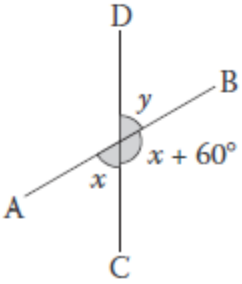

h

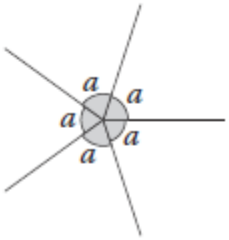

Angles entre paral·leles.

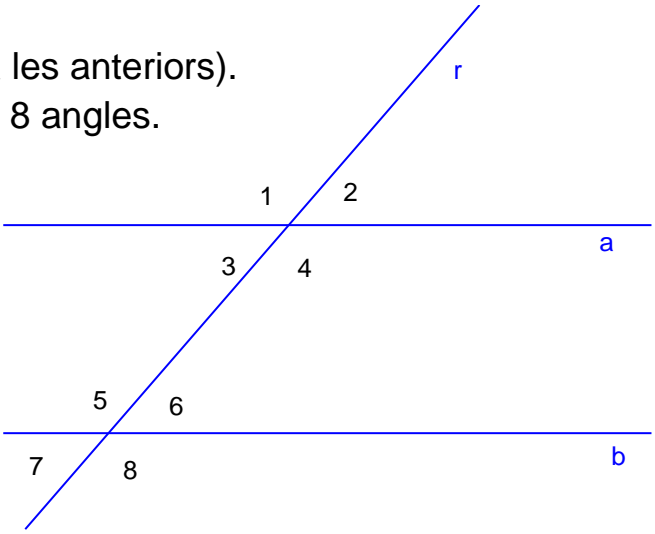

Siguen a i b dues rectes paral·leles.
Siga r una recta transversal (que talla a les anteriors).
La intersecció de les dues rectes forma 8 angles.
Els angles són iguals o suplementaris:

a) $\angle 1 = \angle 4 = \angle 5 = \angle 8$.

b) $\angle 2 = \angle 3 = \angle 6 = \angle 7$.

c) $\angle 1 = 180^{o} - \angle 2 = 180^{o} - \angle 3$.

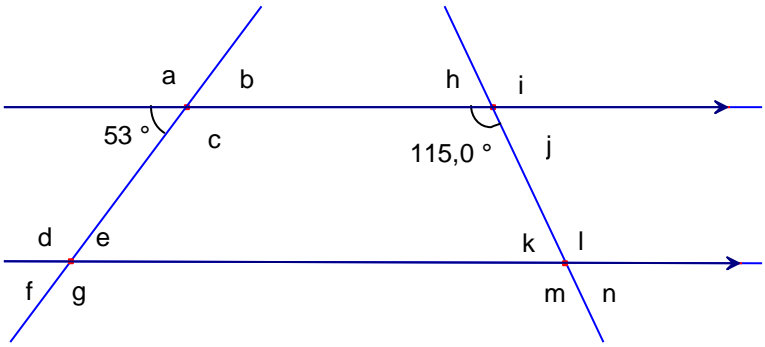

Exercici:
Calcule els angles desconeguts:

Solució:

$b = e = f = 53^{o}$.

a, c, d, g són suplementaris de 53°.

$a = c = d = g = 180^{o} - 53^{o} = 127^{o}$.

$i = m = l = 115^{o}$.

h, j, k, n són suplementaris de 115°.

$h = j = k = n = 180^{o} - 115^{o} = 65^{o}$.

6.-

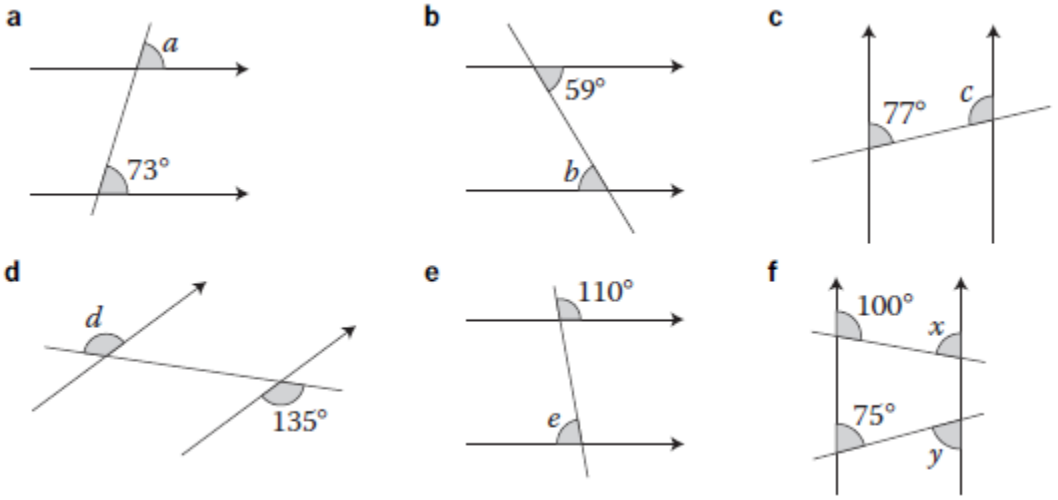

Calculeu els angles desconeguts:

7.-

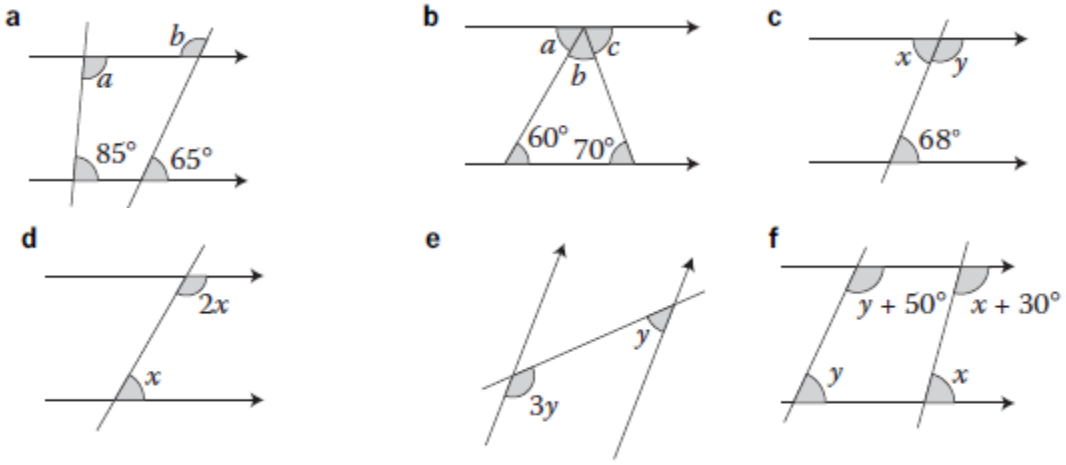

Calculeu els angles desconeguts:

8.-

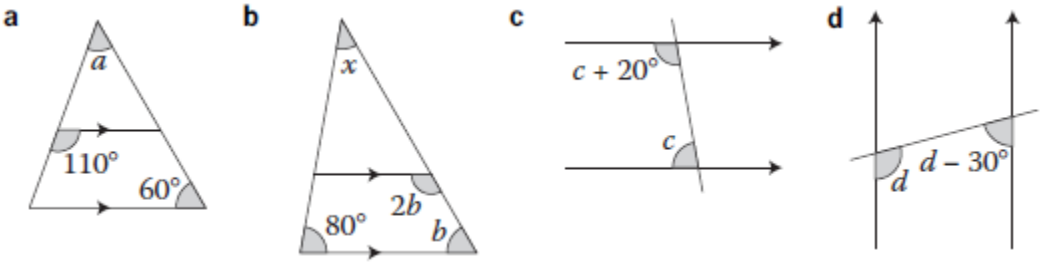

Calculeu els angles desconeguts:

9.- Calculeu l'angle que falta del triangle.

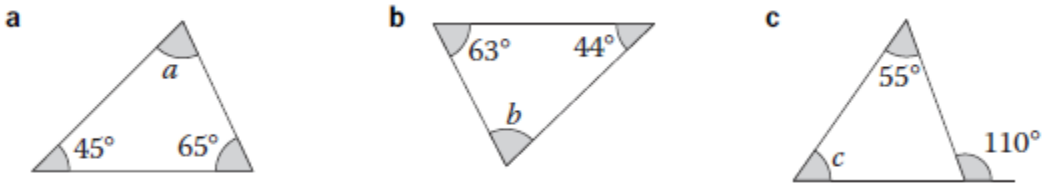

d

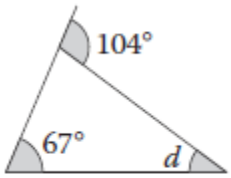

e

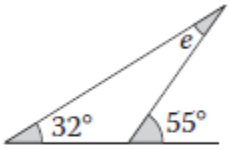

f

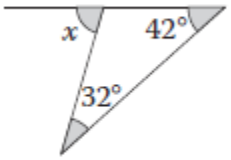

10.- Calculeu l'angle que falta del triangle.

a

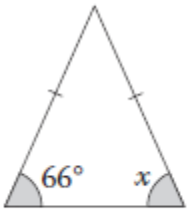

b

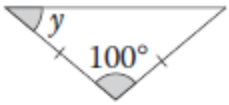

c

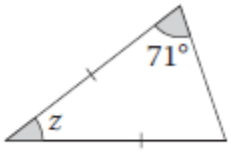

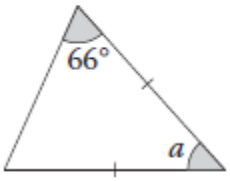

e

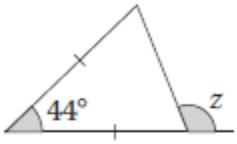

f

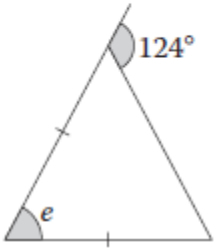

11.

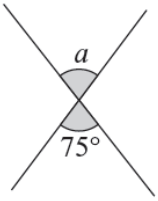

12.

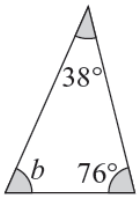

13.

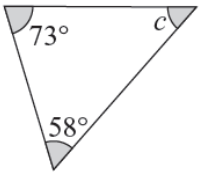

14.

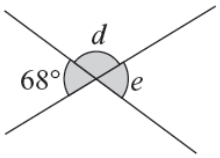

15.

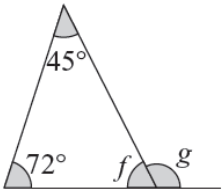

16.

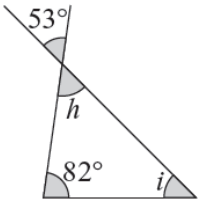

17.

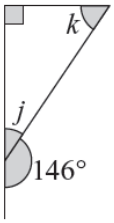

18.

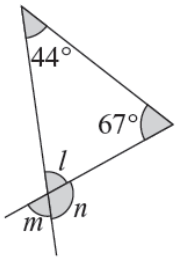

11.- Suma dels angles d'un polígon convex.

Poligon	Suma dels angles
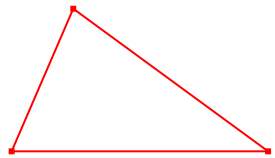	180º
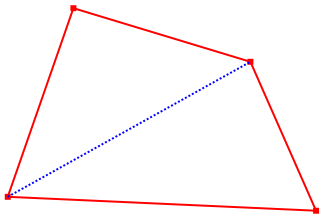	$2 \cdot 180^{o} = 360^{o}$
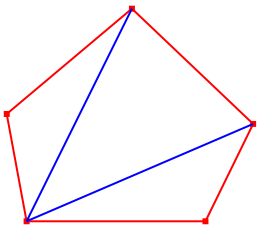	$3 \cdot 180^{o} = 540^{o}$
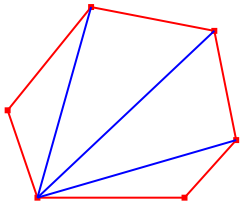	
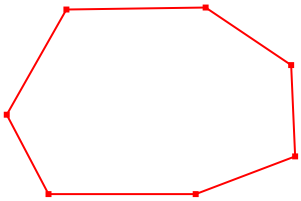	
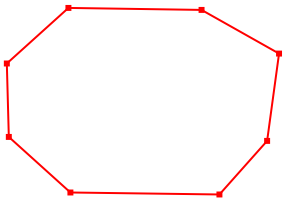	
Polígon de n costats	

12.- Angle central i angle inscrit d'un polígon regular convex

Polígon	Angle central	Angle inscrit
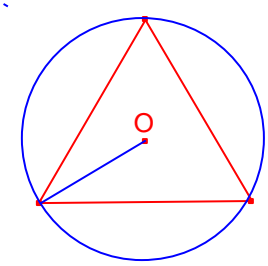	$\frac{360^o}{3} = 120^o$	$\frac{180^o}{3} = 60^o$
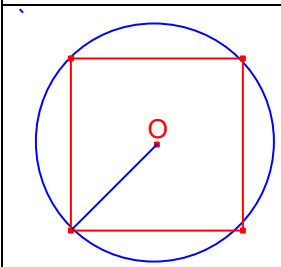	$\frac{360^o}{4} = 90^o$	$\frac{180^o \cdot 2}{4} = 90^o$
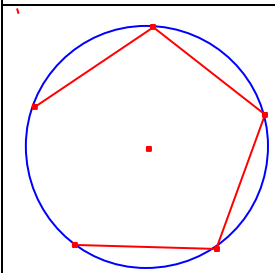	$\frac{360^o}{5} = 72^o$	$\frac{180^o \cdot 3}{5} = 108^o$
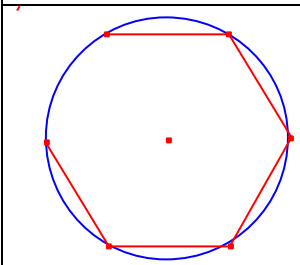		
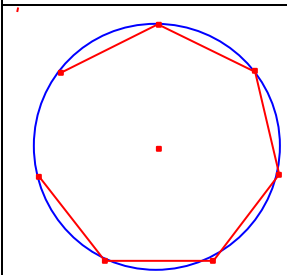		
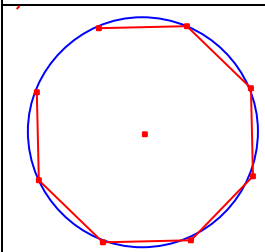		
Polígon de n costats		

11.-

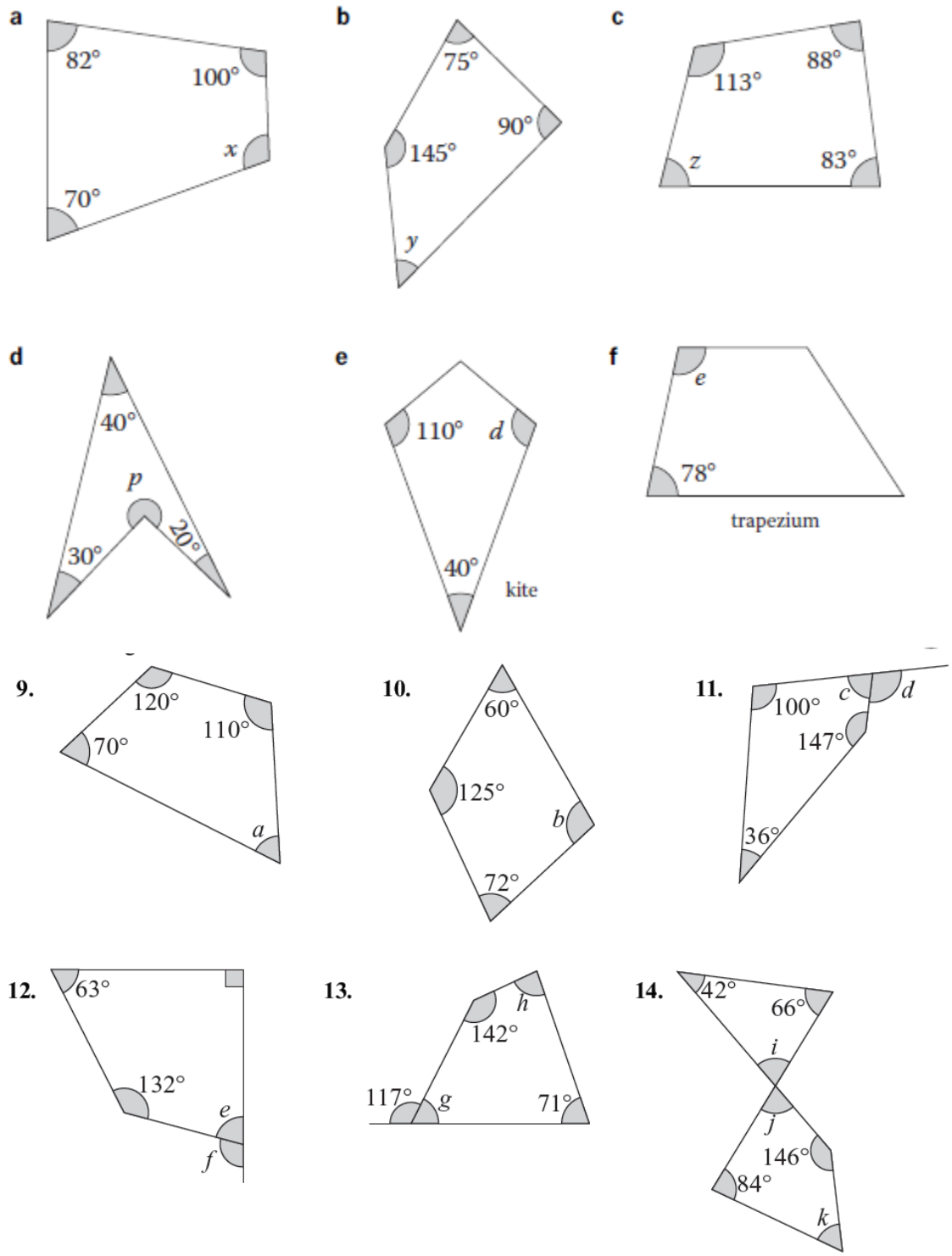

Calculeu l'angle que falta del quadrilàter.

Angles de la circumferència:

Angle	Definició		Mesura
Central	S'anomena **angle central** ∠AOB, l'angle el vèrtex del qual és el centre de la circumferència i els seus costats contenen radis. El conjunt del punts de la circumferència interiors a l'angle s'anomena arc de la circumferència.	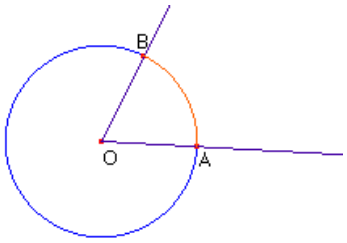	L' angle central mesura el mateix que l'arc que abraça.
Inscrit	S'anomena **angle inscrit** ∠BAC, l'angle el vèrtex del qual és un punt de la circumferència, i els costats són dues cordes de la mateixa.	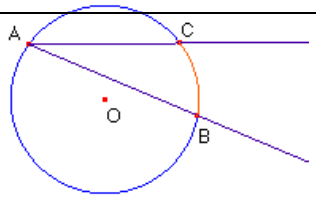	L'angle inscrit d'una circumferència, mesura la meitat que l'arc que abraça.
Semiinscrit	S'anomena **angle semiinscrit** ∠BAC, l'angle el vèrtex del qual és un punt de la circumferència, un costat és una corda i l'altre costat és tangent a la circumferència.	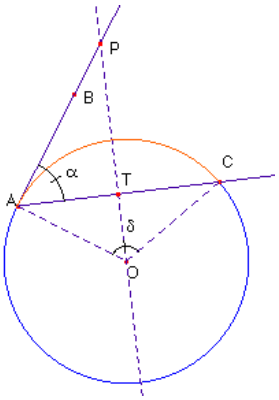	L'angle semiinscrit mesura la meitat de l'arc de circumferència que abraça.
interior	S'anomena **angle interior** ∠BAC, l'angle el vèrtex del qual és un punt interior de la circumferència, i els costats són cordes de la circumferència.	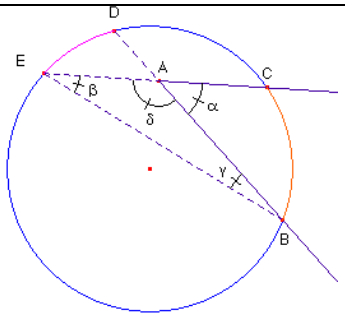	L'angle interior mesura la semisuma dels arcs que abraça.
exterior	S'anomena **angle exterior** ∠BAC, l'angle el vèrtex del qual és un punt exterior a la circumferència, i els costats són cordes o rectes tangents de la circumferència.	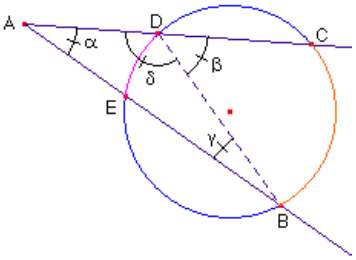	L'angle exterior, mesura la semidiferència dels arcs que abraça.

12.- Calculeu els angles desconeguts

1

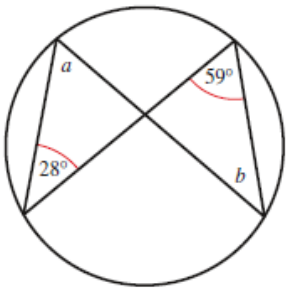

2

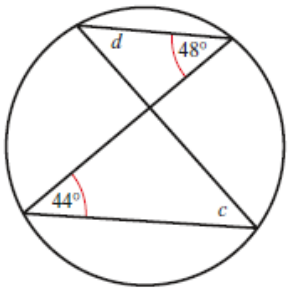

3

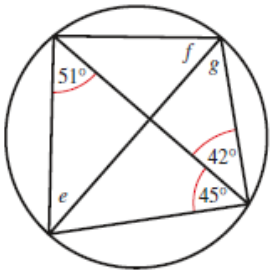

4

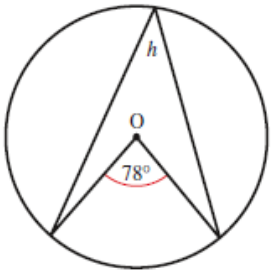

5

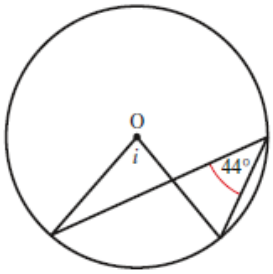

6

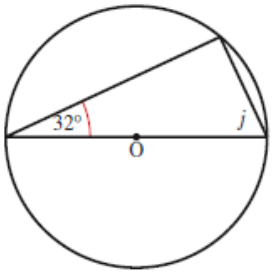

7

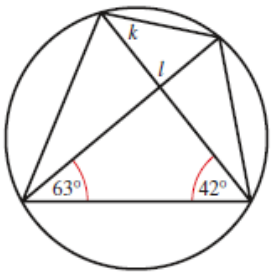

8

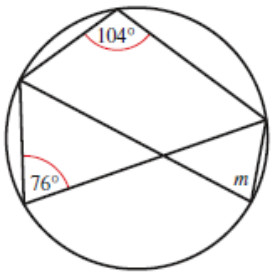

9

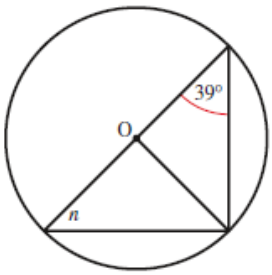

10

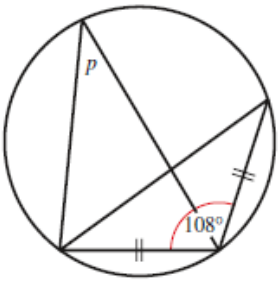

11

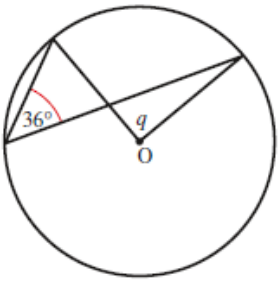

12

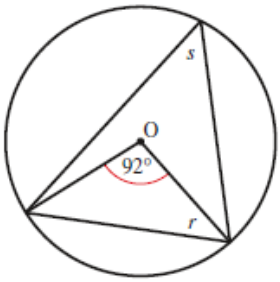

13

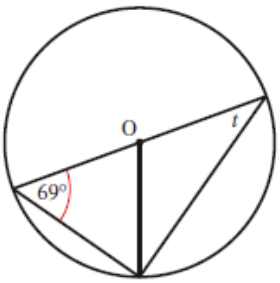

14

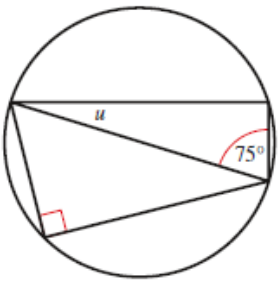

15

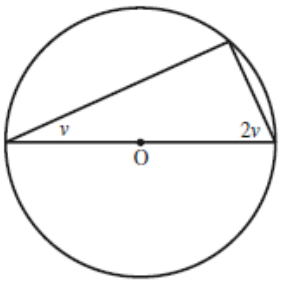

13- Calculeu els angles desconeguts

1

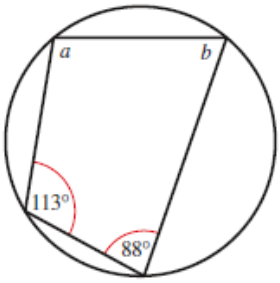

2

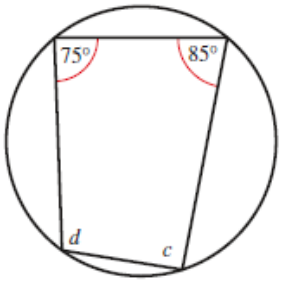

3

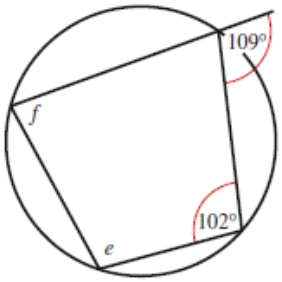

4

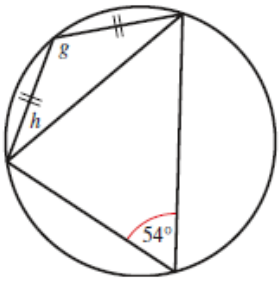

5

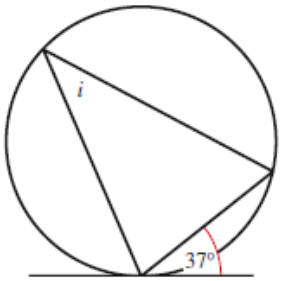

6

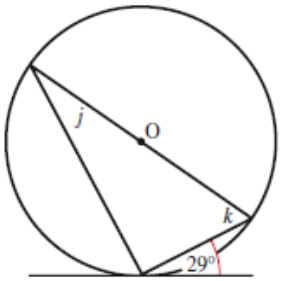

7

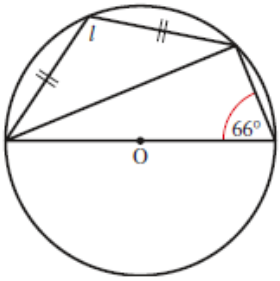

8

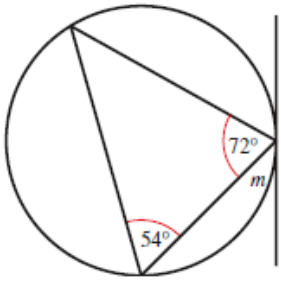

9

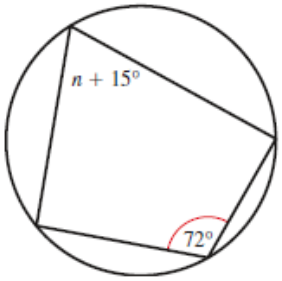

10

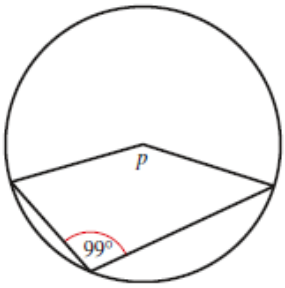

11

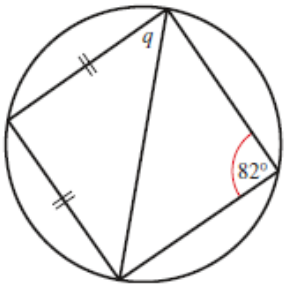

12

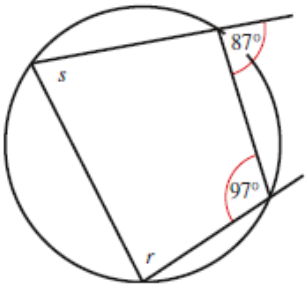

13

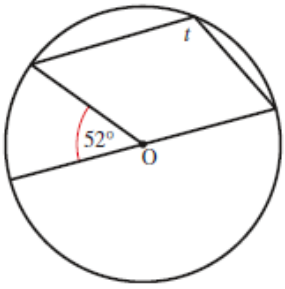

14

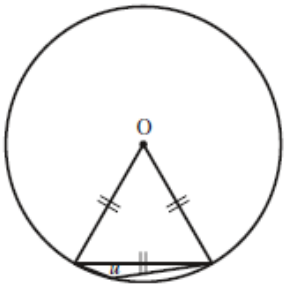

15

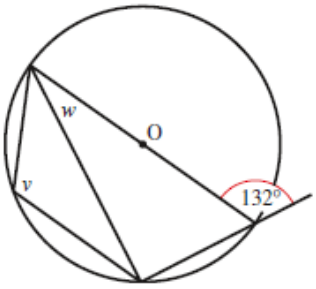